Nombre: _____ Fecha: _____

Ejercicios de Conjuntos

Noción de Conjuntos: Circula el número de elementos en cada conjunto.

1.

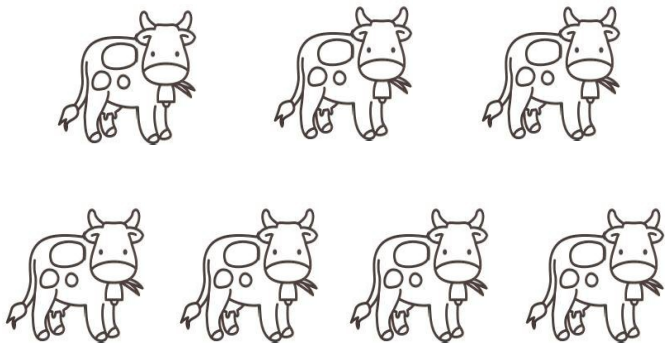

6 7 9

2.

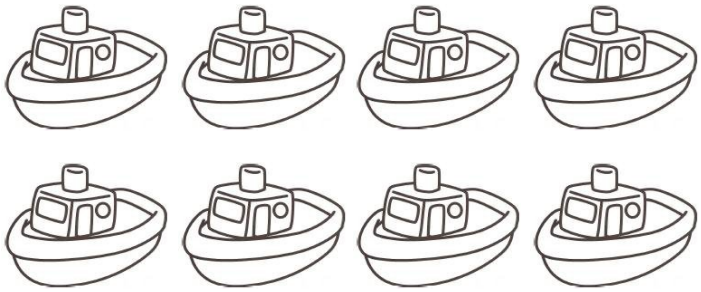

4 9 8

3.

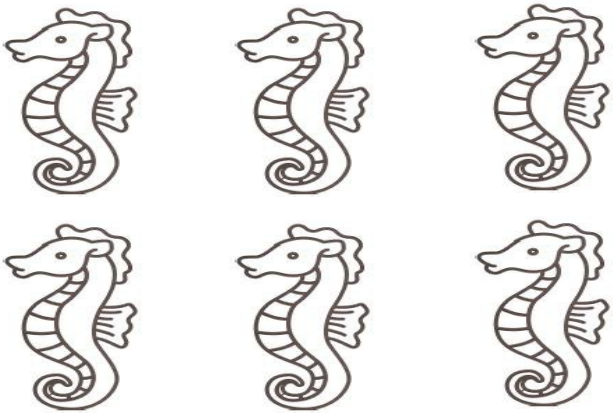

6 8 4

4.

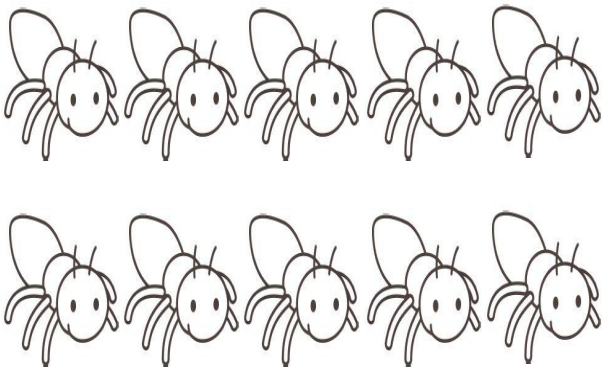

5 10 9