Nombre: _____ Fecha: _____

Ejercicios de Suma

a.

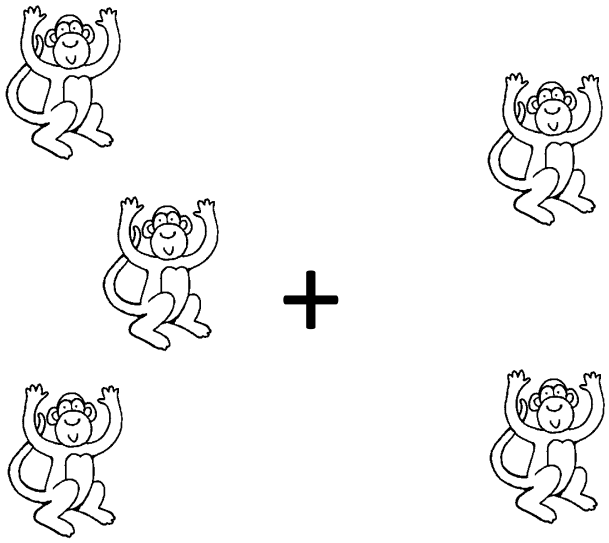

3 + 2 = ___

b.

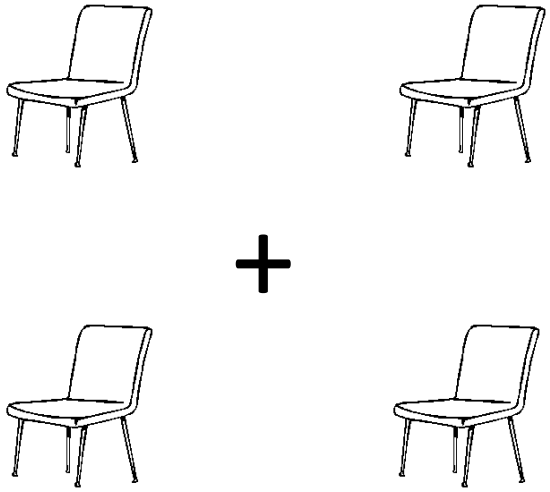

2 + 2 = ___

c.

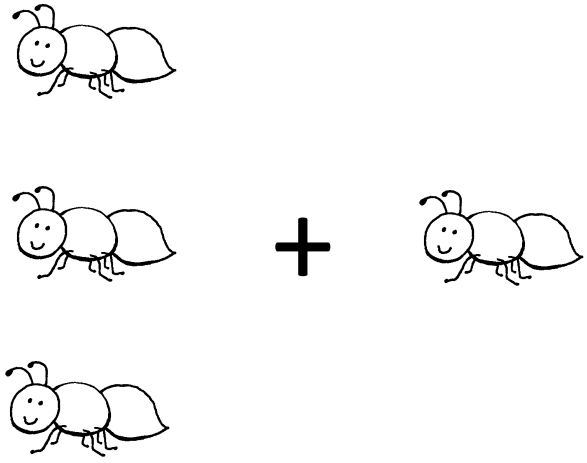

3 + 1 = ___

d.

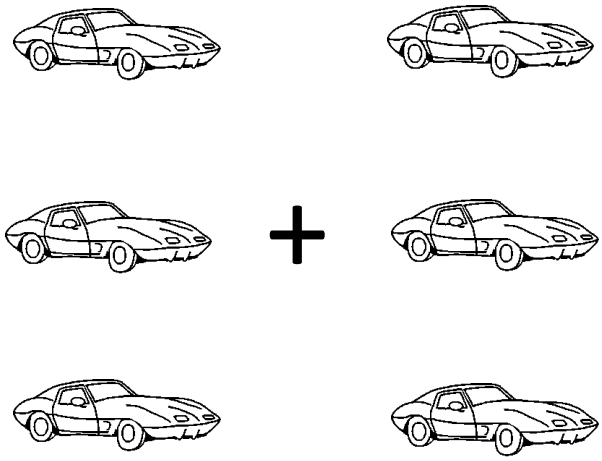

3 + 3 = ___